Name .....

College Lessons

(4 marks)

Start and finish times of lessons

Lesson	Start Time	Finish Time
Maths	3 o'clock	4 o'clock
English	2 o'clock	5 o'clock
I T	1 o'clock	3 o'clock
Sport	2 o'clock	3 o'clock

1a) Which lesson starts at 1 o'clock?

Write your answer in the box below

1b) Which lesson finishes at 5 o'clock?

Write your answer in the box below

1c) How many lessons start at 2 o'clock?

Tick (☑) one box

1 lesson	
2 lessons	
3 lessons	

1d) Which lesson finishes at the same time as the I T lesson?

Tick (☑) one box

Maths	
Sport	

This resource kindly contributed by Ruth Colclough, Newcastle College ruth.colclough@ncl-coll.ac.uk and is based upon Edexcel exemplar papers available at http://www.edexcel.org.uk/ (covers many Entry 1, HD1 Handling Data elements).

Name .....

Train Journeys

(3 marks)

Train Journeys			
Penzance	Mon	Tues	Thurs
Aberdeen	Mon		
St David's			Thurs

Maggie is going on holiday

2a) When can Maggie go to St David's? ***Tick (☑) one box***

Monday ☐ Tuesday ☐ Thursday ☐

2b) Can Maggie go to Aberdeen on Tuesday? ***Tick (☑) one box***

Yes ☐ No ☐

2c) Where can Maggie go on Tuesday? ***Tick (☑) one box***

Penzance ☐ Aberdeen ☐ St David's ☐

This resource kindly contributed by Ruth Colclough, Newcastle College ruth.colclough@ncl-coll.ac.uk and is based upon Edexcel exemplar papers available at http://www.edexcel.org.uk/ (covers many Entry 1, HD1 Handling Data elements).

Name .....

Meals

(5 marks – 1 for a and b, and 3 for c)

These are lunches for two men

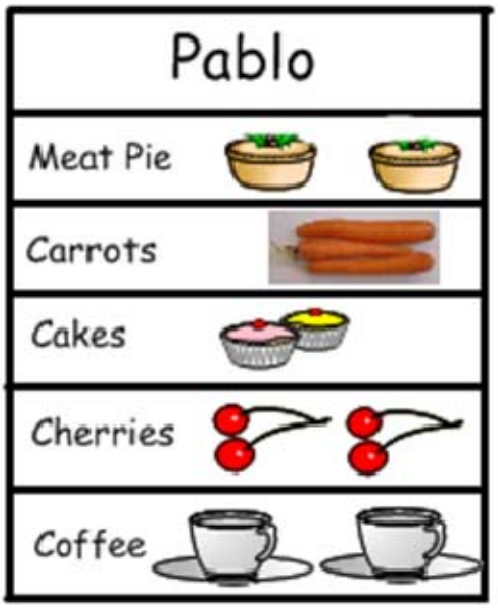

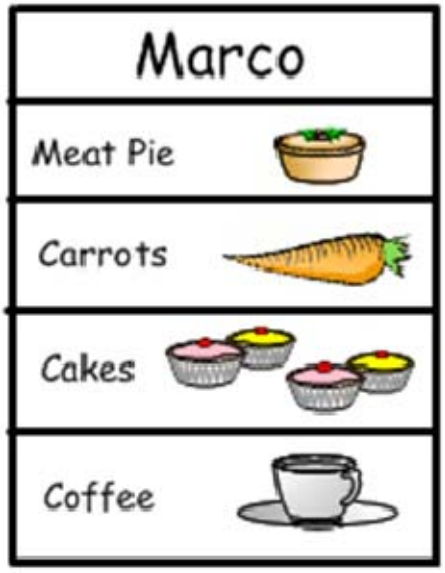

Write your answers in the boxes below the questions

3a) How many Meat Pies are there for Pablo?

3b) How many coffees are there altogether for Marco and Pablo?

3c) Total the items for Pablo and Marco. One has been done for you.

Item	Number altogether for Pablo and Marco
Meat Pies	
Carrots	
Cakes	6
Cherries	

This resource kindly contributed by Ruth Colclough, Newcastle College ruth.colclough@ncl-coll.ac.uk and is based upon Edexcel exemplar papers available at http://www.edexcel.org.uk/ (covers many Entry 1, HD1 Handling Data elements).

Name .....

Telephone Numbers

(4 marks – 1 for a and b, 2 for c)

Here are the telephone numbers of four teachers

Sarah	4343
Ladan	5473
Alison	4467
Mehdi	3463

4a) What is Mehdi's number? ***Write your answer in the box below.***

4b) Who has telephone number 4467? ***Tick (☑) one box.***

Sarah		Ladan		Alison		Mehdi	

4c) Which 2 people have numbers that start with 4?
Write your answers in the boxes below.

This resource kindly contributed by Ruth Colclough, Newcastle College ruth.colclough@ncl-coll.ac.uk and is based upon Edexcel exemplar papers available at http://www.edexcel.org.uk/ (covers many Entry 1, HD1 Handling Data elements).

Name .....

Stationery

(4 marks – 3 for a and1 for b)

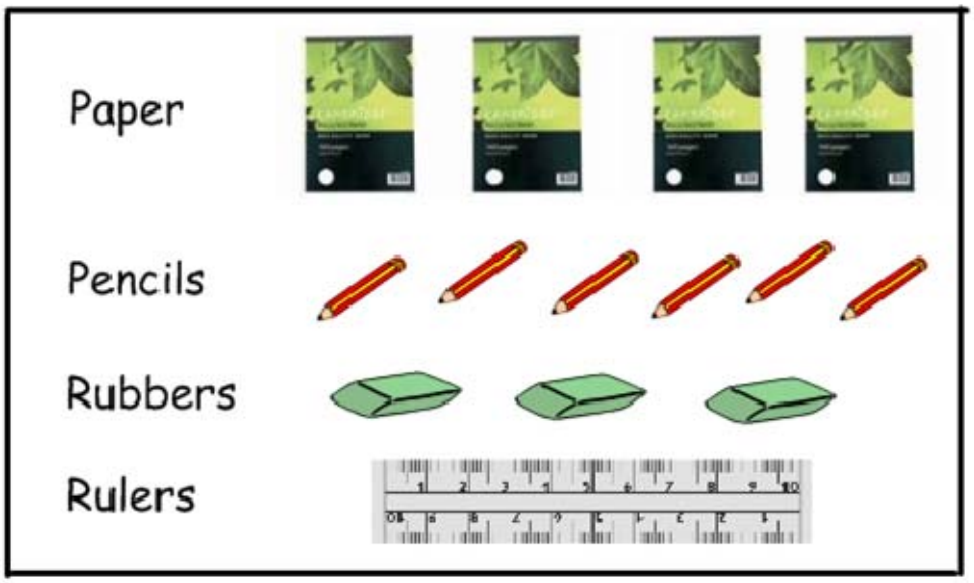

Look at the stationery list.

5a) Complete the table below. One has been done for you.

Box	Number
Paper	
Pencils	
Rubbers	3
Rulers	

5b) Are there more Rubbers than Pencils? ***Tick (☑) one box.***

Yes ☐ No ☐

Name .....

In the Bathroom
(2 marks)

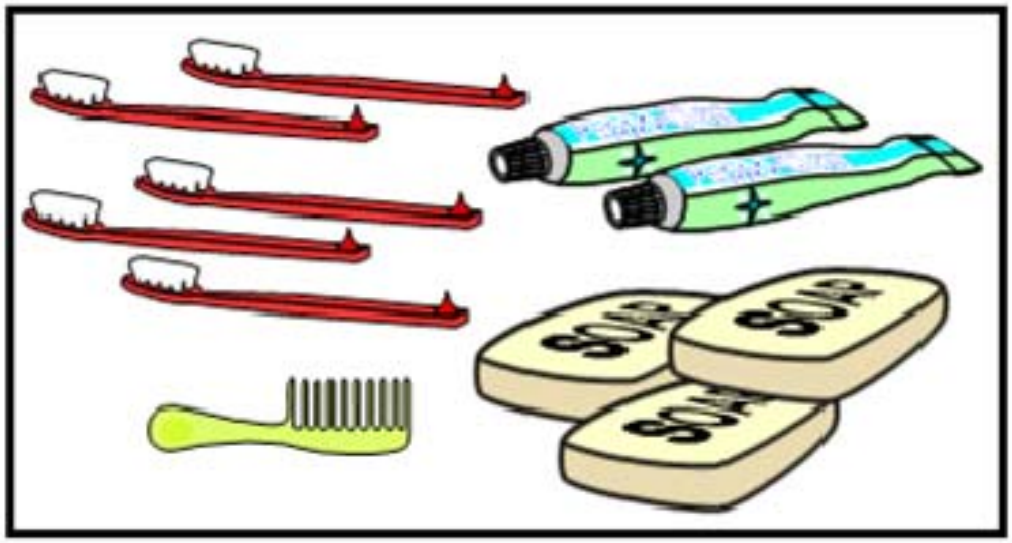

6a) There are 4 toothbrushes in the bathroom. Is this True or False?
Tick (☑) one box

True ☐ False ☐

6b) There are 3 bars of soap in the bathroom. Is this True or False?
Tick (☑) one box

True ☐ False ☐

This resource kindly contributed by Ruth Colclough, Newcastle College ruth.colclough@ncl-coll.ac.uk and is based upon Edexcel exemplar papers available at http://www.edexcel.org.uk/ (covers many Entry 1, HD1 Handling Data elements).

Name .....

Shopping

(3 marks)

These people have been shopping and have bought some clothes

Name	Shopping
Ali	Jeans
Beth	Jeans
Dana	Hat
Raja	Jeans
Adam	Hat
Kenan	Hat
Shwan	Jeans

7a) Complete the following table for the people who have been shopping

Jeans	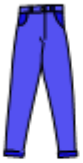
Hat	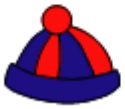

7b) Did more people buy jeans than a hat?

Tick (☑) one box

Yes ☐ No ☐

This is the end of the test!

This resource kindly contributed by Ruth Colclough, Newcastle College ruth.colclough@ncl-coll.ac.uk and is based upon Edexcel exemplar papers available at http://www.edexcel.org.uk/ (covers many Entry 1, HD1 Handling Data elements).

Answers

College Lessons (4 marks)

1a) Which lesson starts at 1 o'clock? IT
1b) Which lesson finishes at 5 o'clock? English
1c) How many lessons start at 2 o'clock? 2 lessons
1d) Which lesson finishes at the same time as the IT lesson? Sport

Train Journeys (3 marks)

2a) When can Maggie go to St David's? Thursday
2b) Can Maggie go to Aberdeen on Tuesday? No
2c) Where can Maggie go on Tuesday? Penzance

Meals (5 marks)

3a) How many Meat Pies are there for Pablo? 2
3b) How many coffees are there altogether for Marco and Pablo? 3
3c) Total the items for Pablo and Marco. One has been done for you.

Item	Number altogether for Pablo and Marco
Meat Pies	3
Carrots	4
Cakes	6
Cherries	4

Telephone Numbers (4 marks)

4a) What is Mehdi's number? 3463
4b) Who has telephone number 4467? Alison
4c) Which 2 people have numbers that start with 4? Sarah and Alison

Stationery (4 marks)

5a) Complete the table (see right).
5b) Are there more rubbers than pencils? No

Box	Number
Paper	4
Pencils	6
Rubbers	3
Rulers	1

In The Bathroom (2 marks)

6a) There are 4 toothbrushes in the bathroom. Is this True or False? False
6b) There are 3 bars of soap in the bathroom. Is this True or False? True

Shopping (3 marks)

7a)

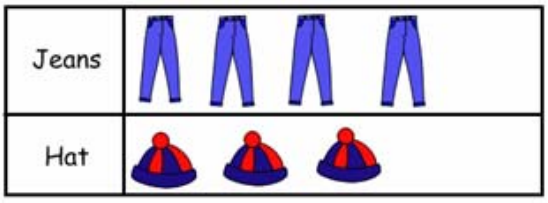

See chart right.
7b) Did more people buy jeans than a hat? Yes

Max score = 25

Pass mark is 80% (student must achieve at least 20/25).

This resource kindly contributed by Ruth Colclough, Newcastle College ruth.colclough@ncl-coll.ac.uk and is based upon Edexcel exemplar papers available at http://www.edexcel.org.uk/ (covers many Entry 1, HD1 Handling Data elements).